Review
（addition）

Putuo District
Changzheng Central Primary School, Shanghai
Coco朱文静

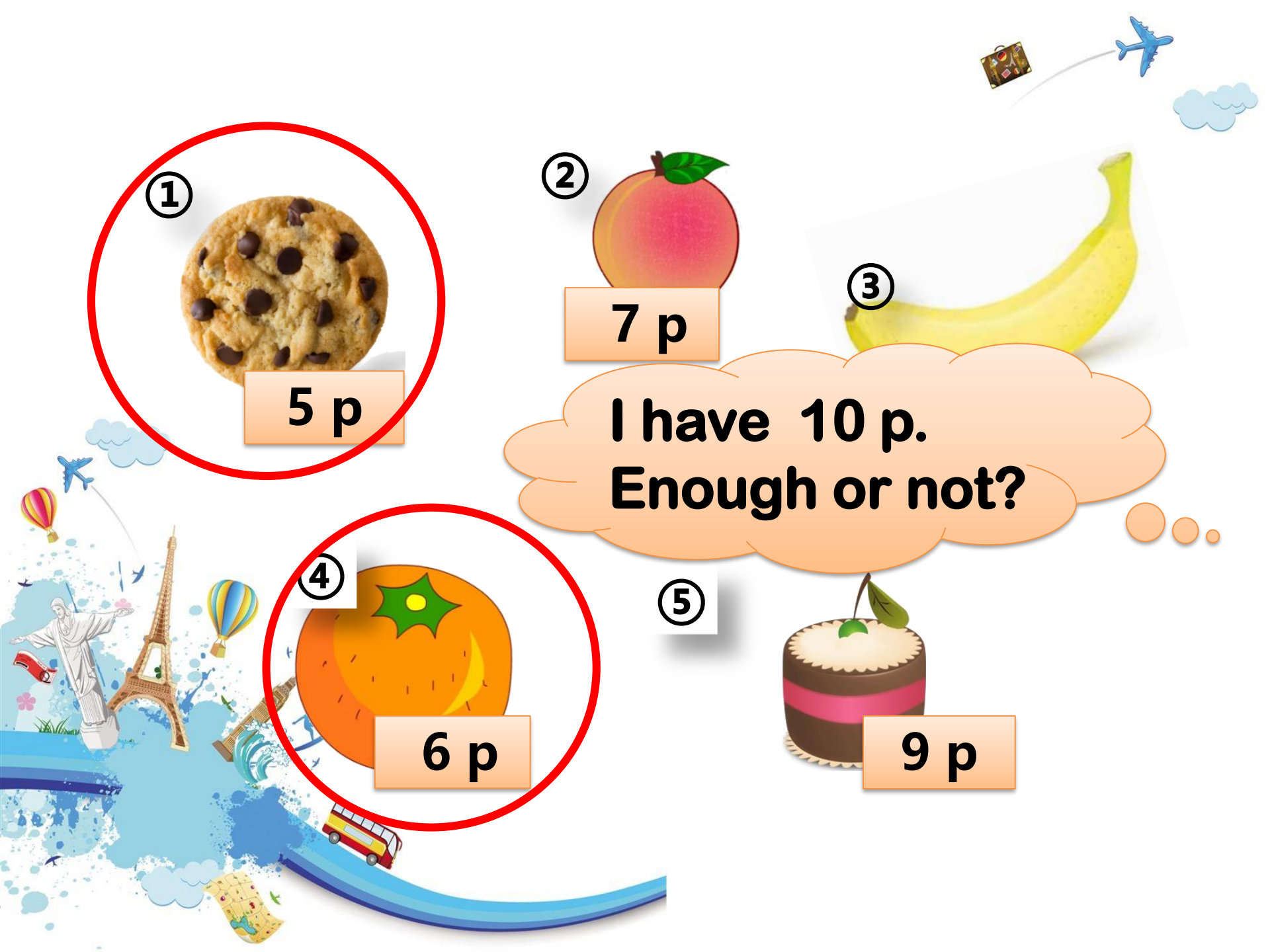
①
5 p
②
7 p
③
I have 10 p.
Enough or not?
④
6 p
⑤
9 p

Task1

$$5 + 6 = 11$$

$$5 + 5 = 10$$

$$10 + 1 = 11$$

5 + 6 =

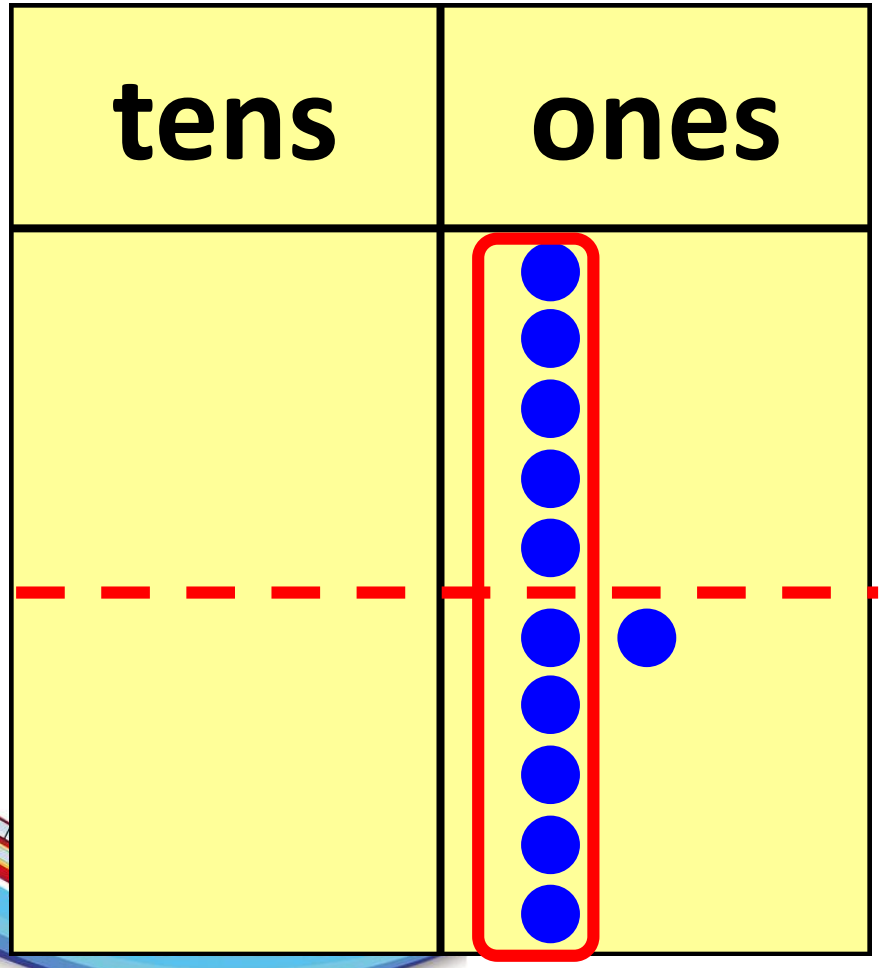

5 + 6 = 11

tens	ones
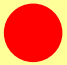	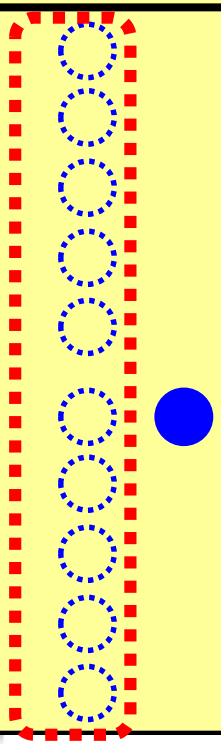

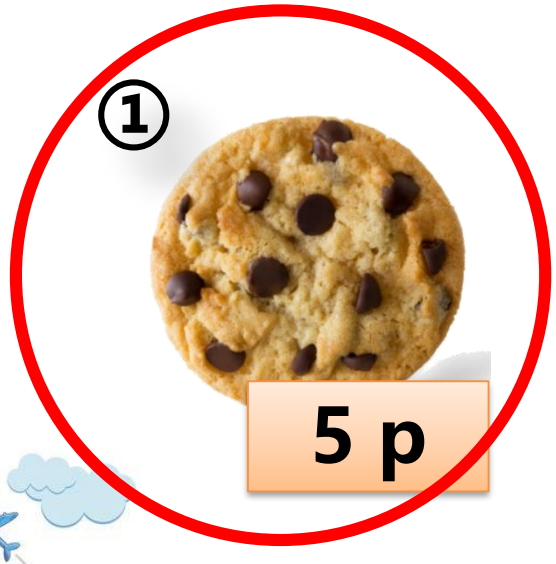

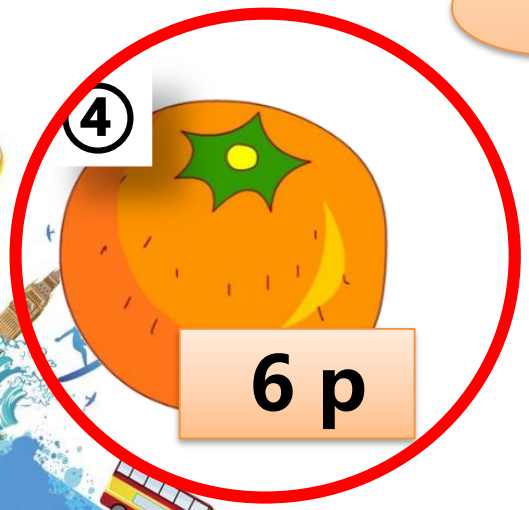

I have 10 p.
Enough or not?

10<11
It is not enough.

Task II

②

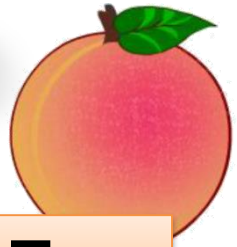

7 p

③

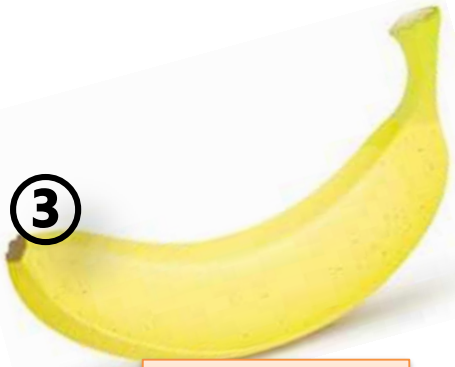

3 p

- Please choose a fruit with the cake.
- Write down the number sentence and the procedure of calculation.

⑤

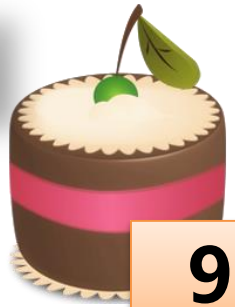

9 p

②

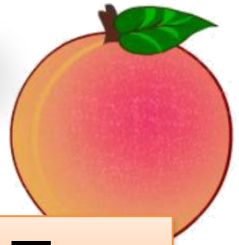

7 p

⑤

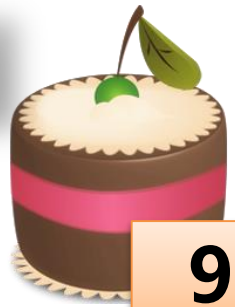

9 p

$$7 + 9 = 16$$

$$7 + 3 = 10$$

$$10 + 6 = 11$$

首页

下一页

③

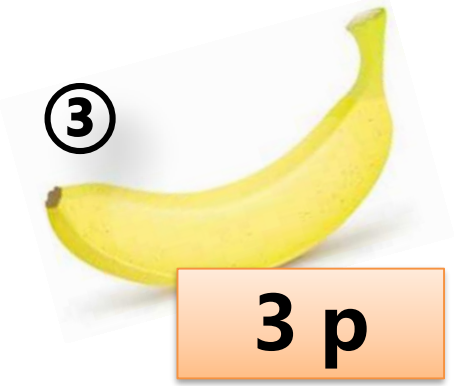

3 p

⑤

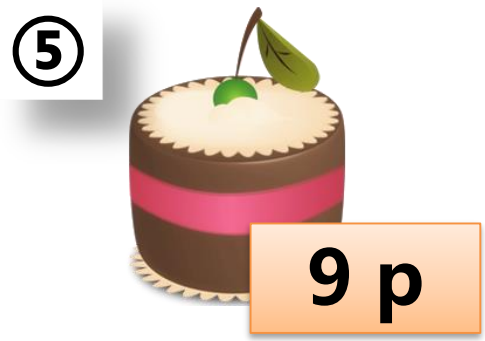

9 p

$$3 + 9 = 12$$

$$3 + 7 = 10$$

$$10 + 2 = 12$$

首页

下一页

Practice I

8 + 7 =□

8 +□=□

□ +□=□

4 + 8 =

_____

_____

Practice II

8+7= 15

4+7=11

5+6= 11

8+3=11

9+3= 12

9+9=18

7+7= 14

6+9=15